Quelle est l'heure indiquée ? Écris-la. N'oublie pas de regarder si c'est am ou pm.

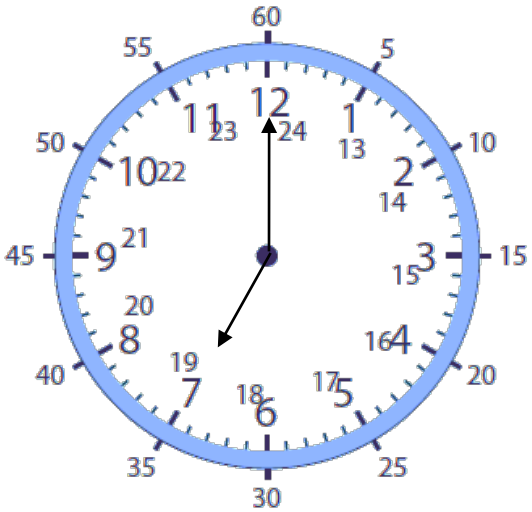

_____ : _____ am

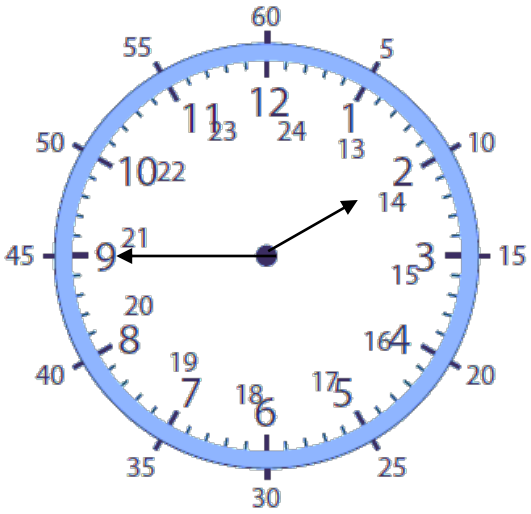

_____ : _____ pm

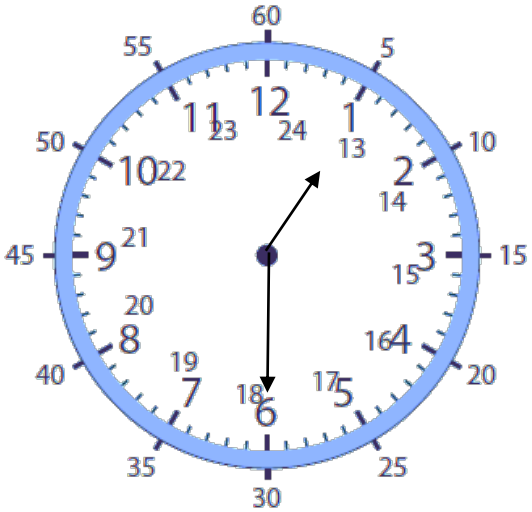

_____ : _____ pm

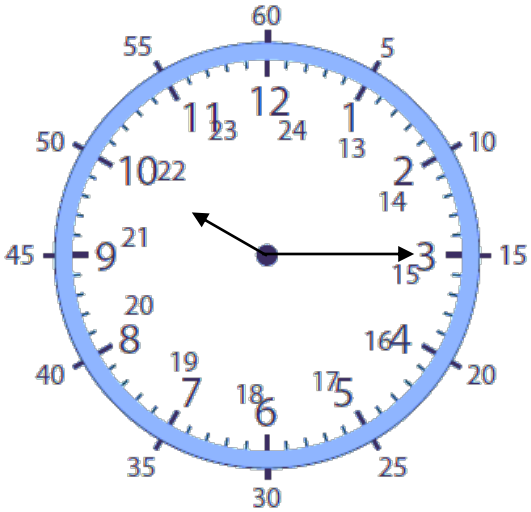

_____ : _____ am

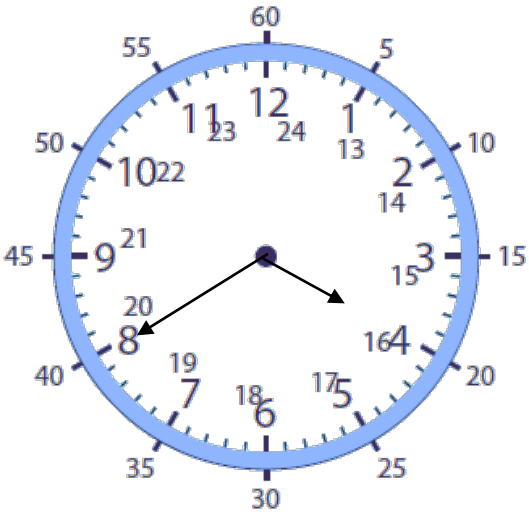

_____ : _____ pm

Mille Merveilles.com©
Impression sous abonnement seulement

Quelle est l'heure indiquée ? Écris-la. N'oublie pas de regarder si c'est am ou pm.

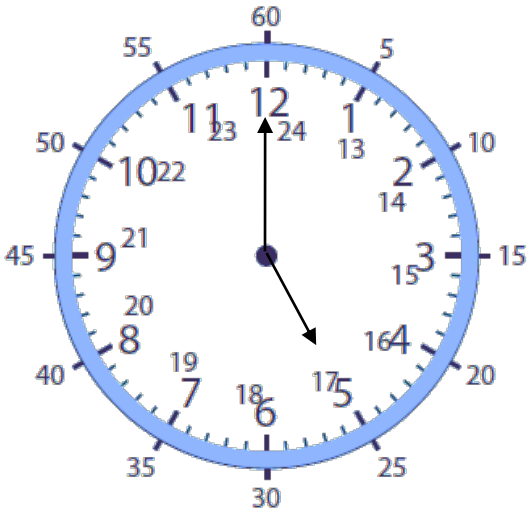

_____ : _____ pm

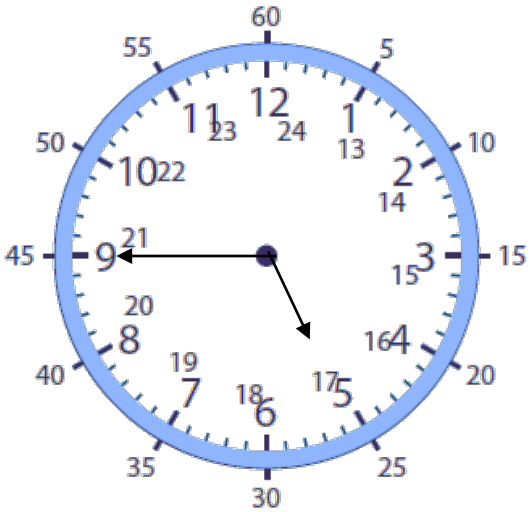

_____ : _____ am

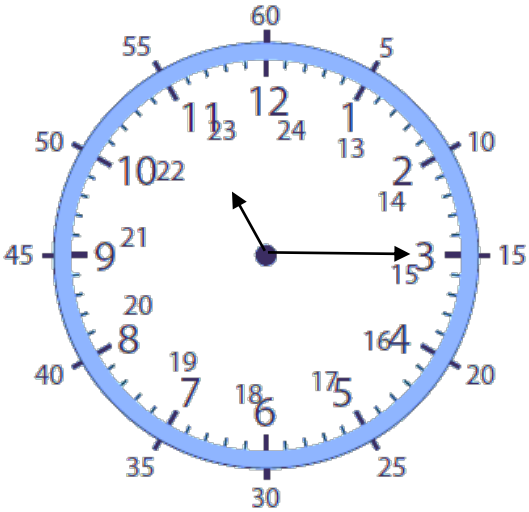

_____ : _____ am

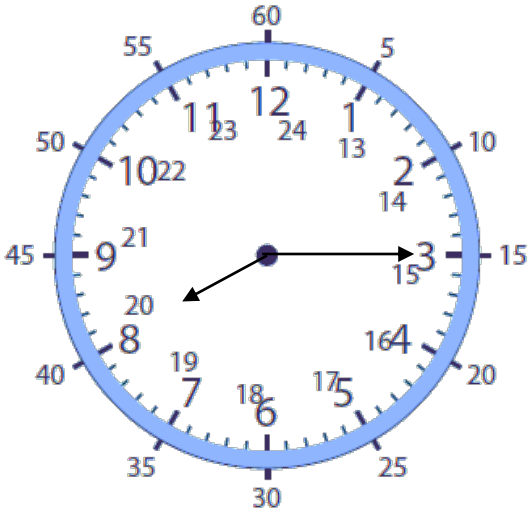

_____ : _____ pm

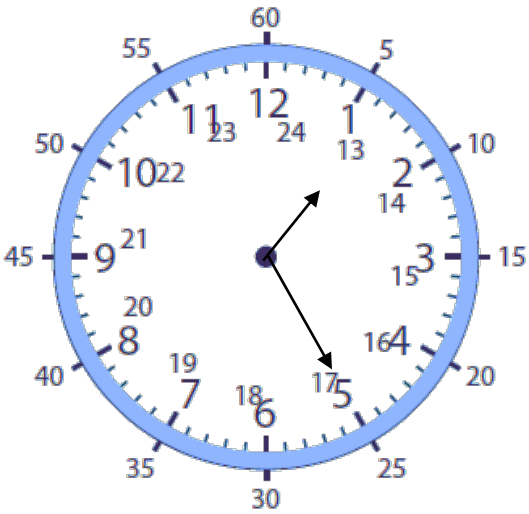

_____ : _____ am

Mille Merveilles.com©
Impression sous abonnement seulement

Dessine l'aiguille des heures et des minutes sur l'horloge.

12 : 15

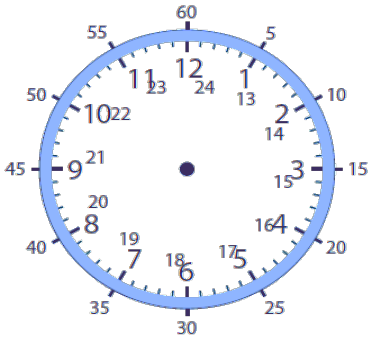

21 : 30

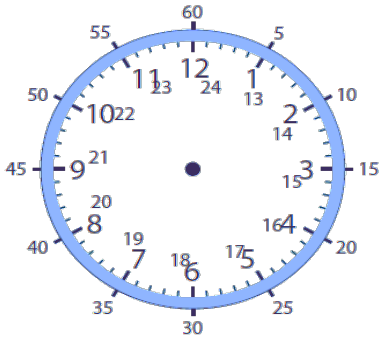

6 : 45

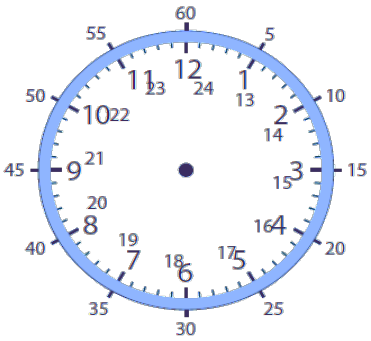

17 : 55

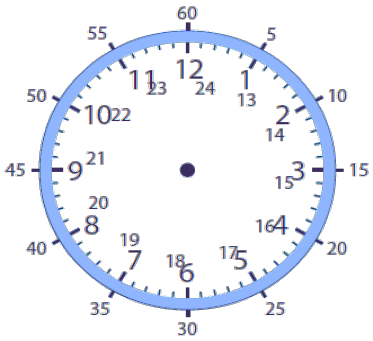

13 : 30

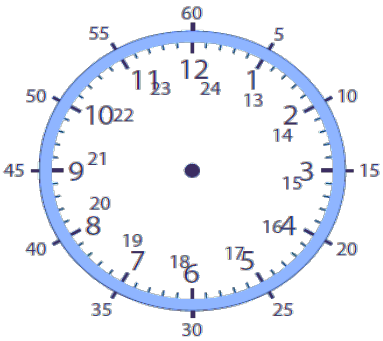

2 : 40

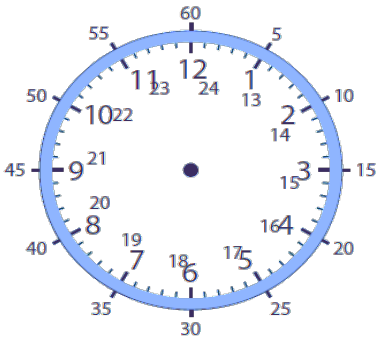

Complète les égalités.

120 minutes = _____ heures

180 minutes = _____ heures

1 semaine = _____ jours

14 jours = _____ semaines

1 heure = _____ minutes

1 jour = _____ heures

Mille Merveilles.com©
Impression sous abonnement seulement.

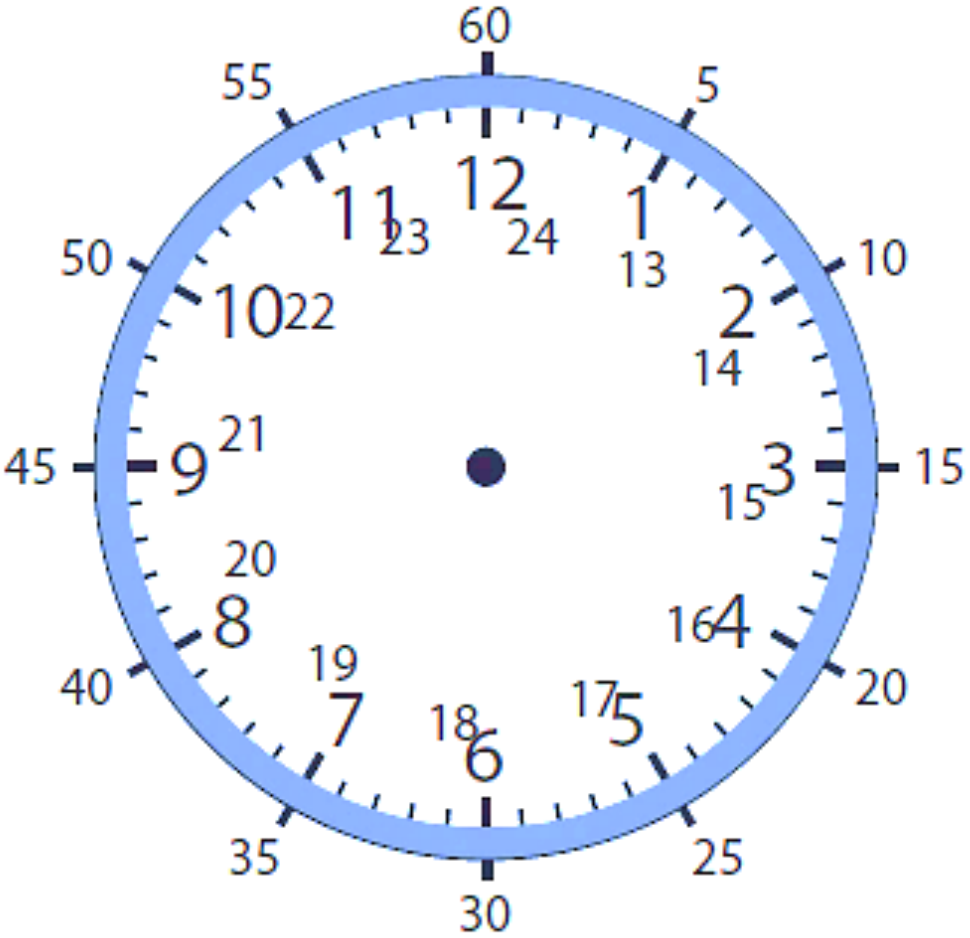
60
5
10
15
20
25
30
35
40
45
50
55
12 24
1 13
2 14
3 15
4 16
5 17
6 18
7 19
8 20
9 21
10 22
11 23

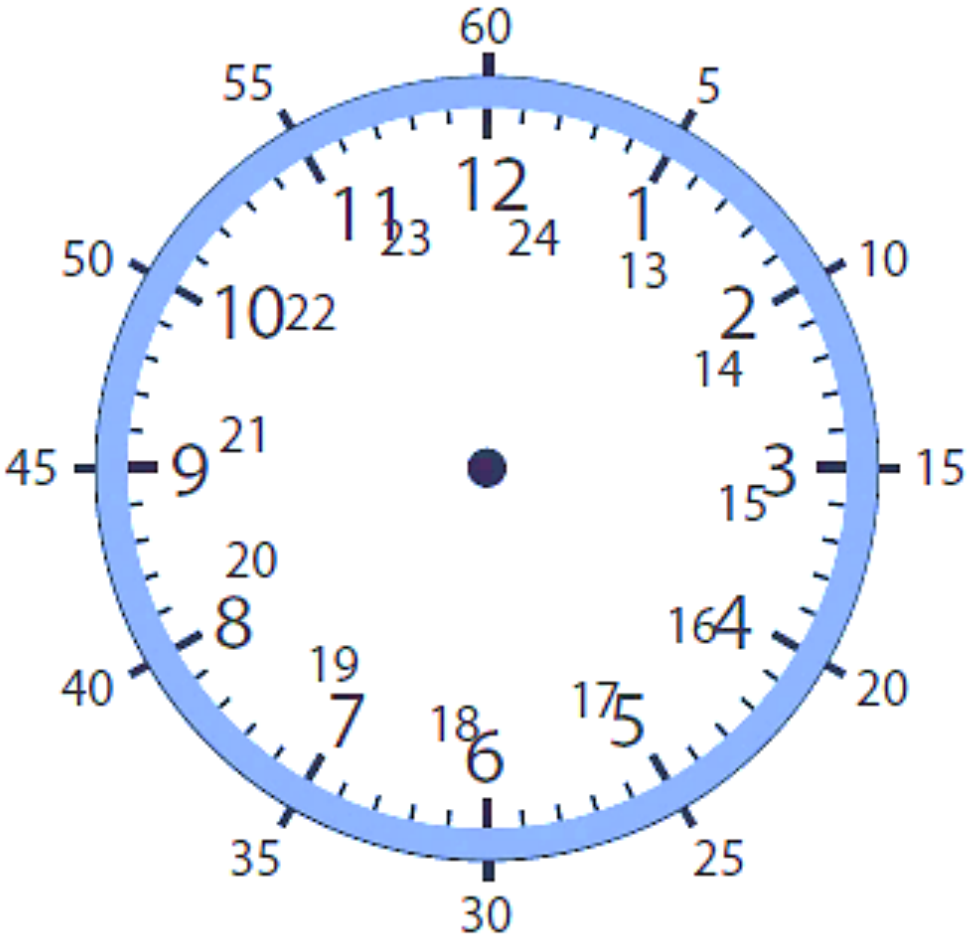
60
5
10
15
20
25
30
35
40
45
50
55
12 24
1 13
2 14
3 15
4 16
5 17
6 18
7 19
8 20
9 21
10 22
11 23